Name : _____ Score : _____

Sheet 1

Bar Graph - Garden Creatures

Lily collected a data of garden creatures that she saw while walking through her garden.
Help Lilly to draw a bar graph to represent the data.

Ladybug	Grasshopper	Dragonfly	Butterfly
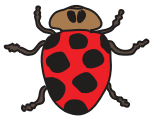	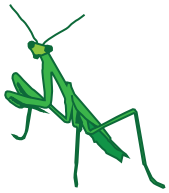	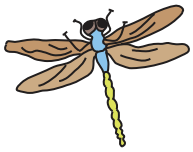	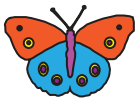
7	3	5	9

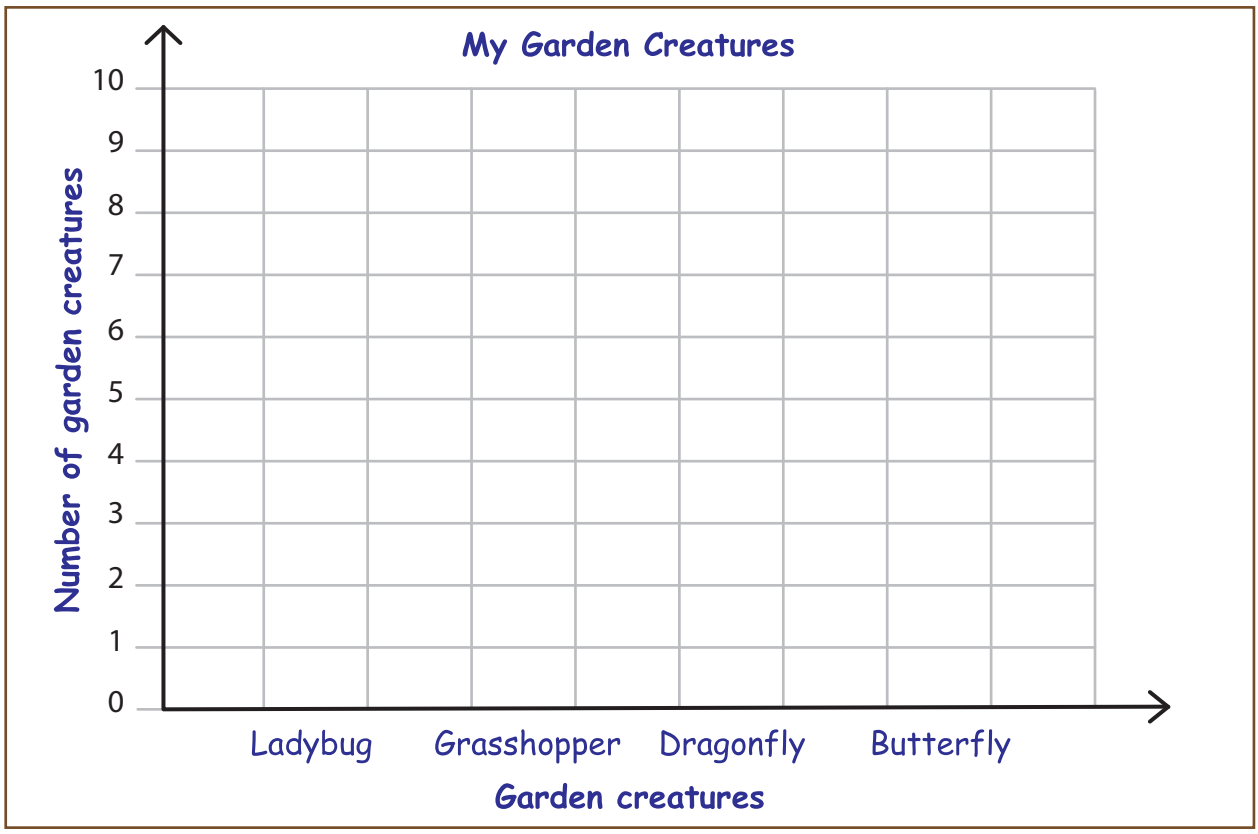

1) How many grasshoppers did she see? _____

2) Did she see more ladybugs or dragonflies? _____

3) Which creature did she the most? _____

4) Name all the four garden creatures.

_____

Name : _____ Score : _____

Answer Key

Sheet 1

Bar Graph - Garden Creatures

Lily collected a data of garden creatures that she saw while walking through her garden.
Help Lilly to draw a bar graph to represent the data.

Ladybug	Grasshopper	Dragonfly	Butterfly
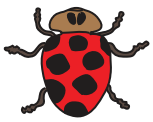	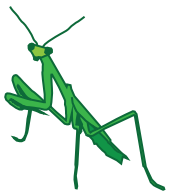	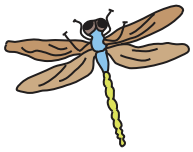	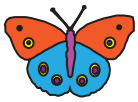
7	3	5	9

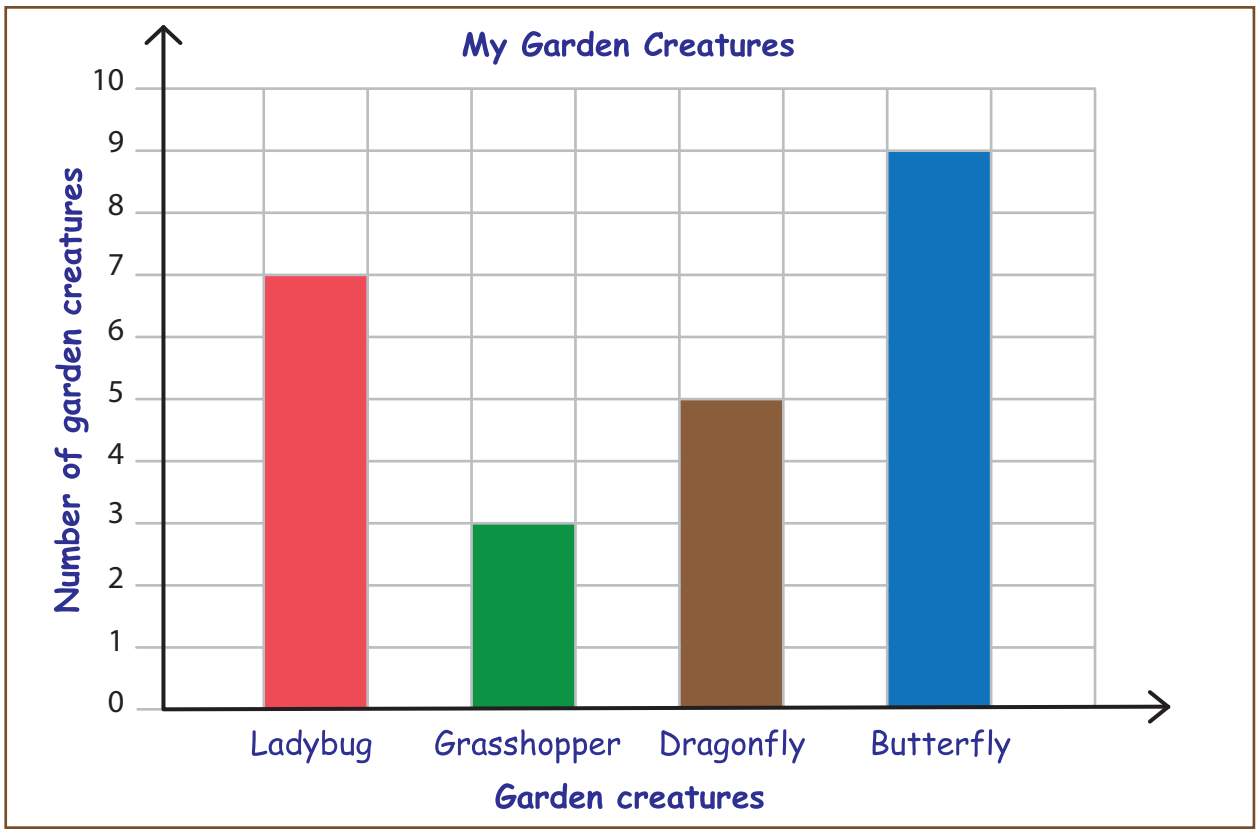

1) How many grasshoppers did she see? 3

2) Did she see more ladybugs or dragonflies? Ladybugs

3) Which creature did she the most? Butterflies

4) Name all the four garden creatures.

Ladybug, Grasshopper, Dragonfly, Butterfly